Name_____

Imbalances!

Part Two

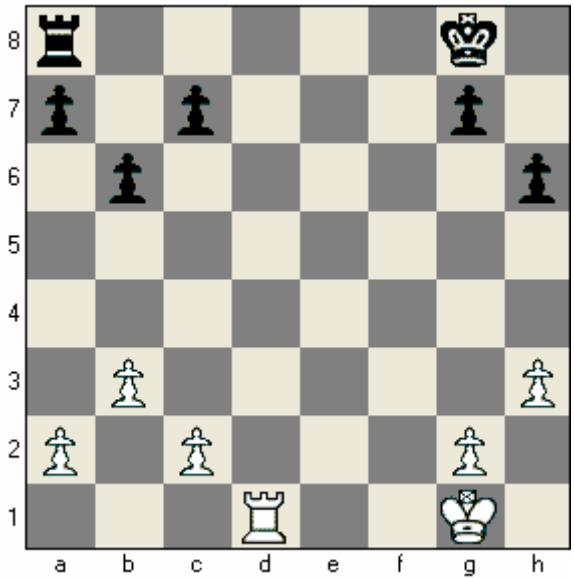

Which imbalance is shown here? Circle one!

Key Squares_Files, Initiative, Superior Minor piece

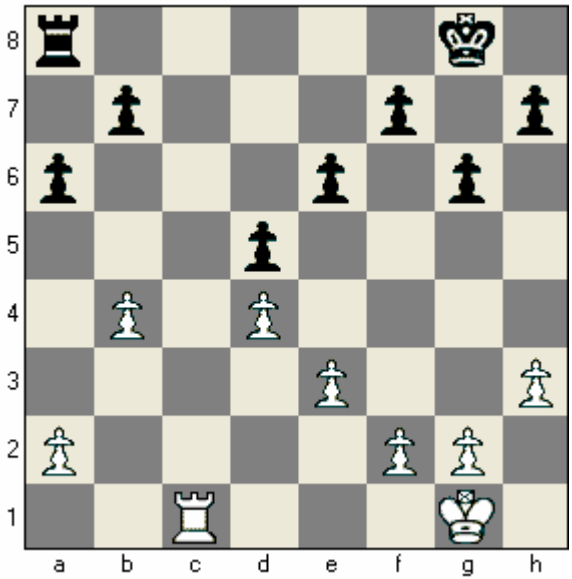

Which imbalance is shown here? Circle one!

Key Squares_Files, Initiative, Superior Minor piece

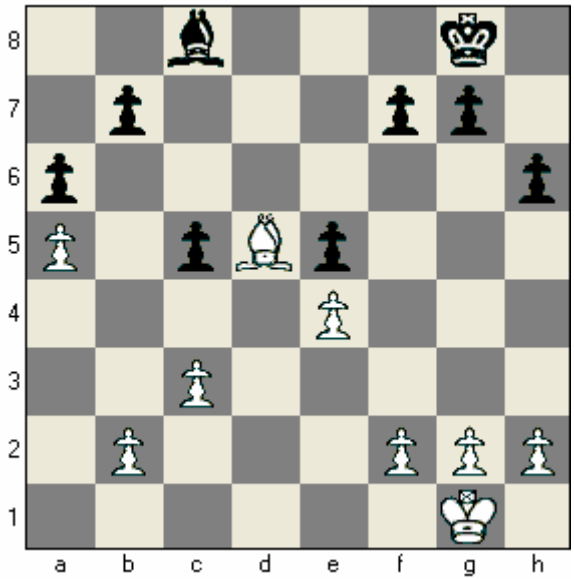

Which imbalance is shown here? Circle one!

Key Squares_Files, Initiative, Superior Minor piece

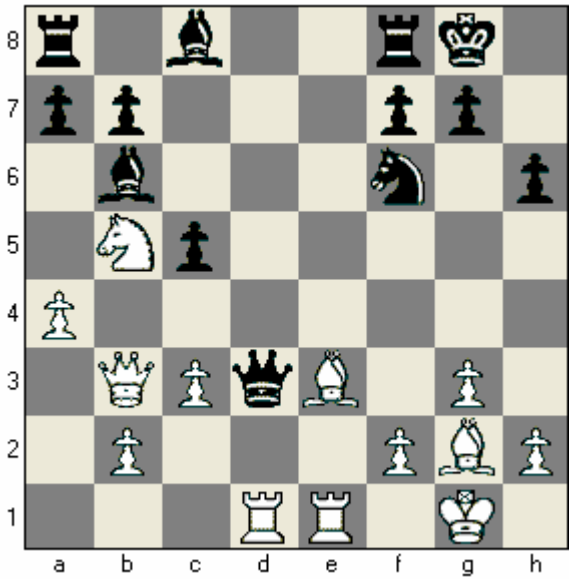

Which imbalance is shown here? Circle one!

Key Squares_Files, Initiative, Superior Minor piece

Copyright © 2001-2004 Know Chess!

Definitions of the various imbalances may be found at www.Knowchess.com