Name_____

Mate in Two

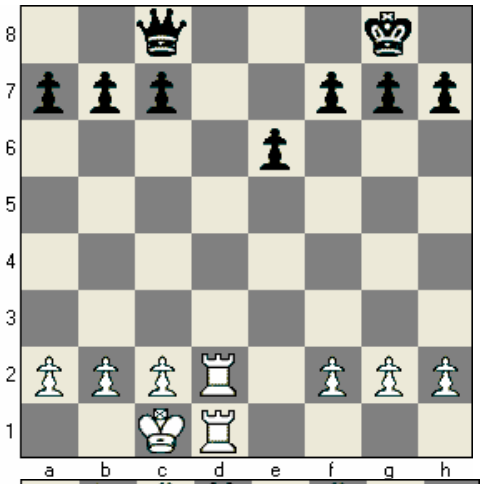

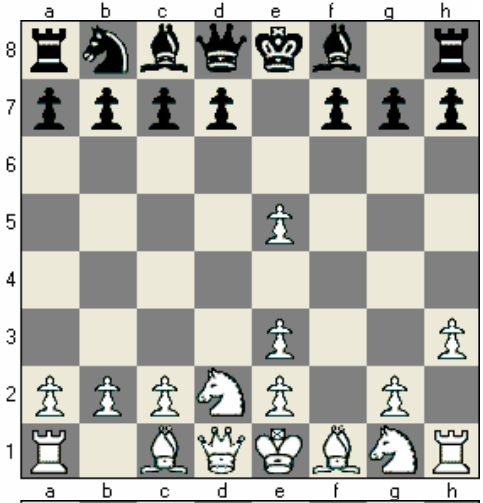

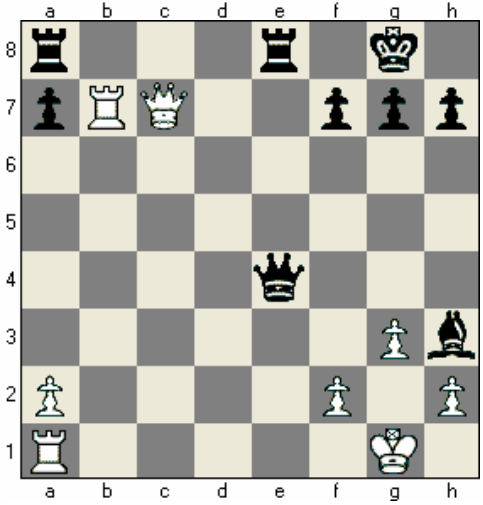

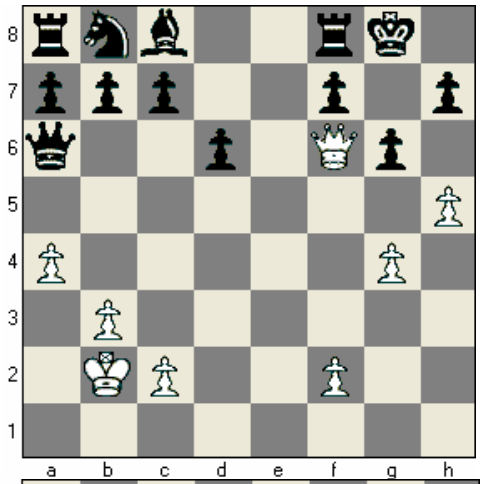

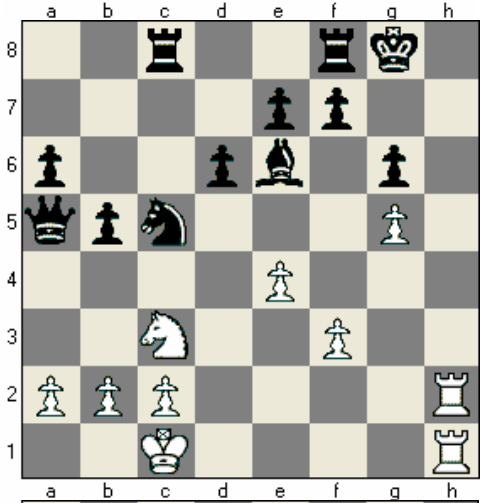

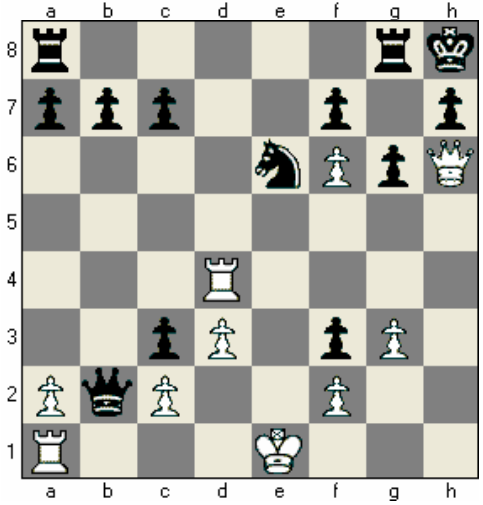

In diagram 1, 2, 4, 5, and 6 White forces a checkmate in two moves, wile Black forces a checkmate in two moves in diagram 3.

How does White crash through?

Copyright 2001-2004 Know Chess!